Thakur Educational Trust's (Regd.)

# THAKUR VIDYA MANDIR HIGH SCHOOL & JUNIOR COLLEGE

## II Terminal Examination 2015-16

## Subject : English

**Std: III** **MARKS: 80**

**DATE - 28/01/2016** **Time : 2.45 hrs**

**QIA] Fill in the blanks :** **(6)**

1. Olympic games are held every _____ year.
2. Sindbad set sail with a company of _____.
3. The other body parts cannot see the work done by the _____.
4. The animals had a _____ idea.
5. The king was extremely fond of _____.
6. The girl thought she would become a _____.

**B] Match the column :** **(5)**

| A | B |
|---|---|
| 1. frog | a) wanting something very badly |
| 2. winter and spring | b) good and kind |
| 3. worthless | c) pretty little pond |
| 4. teacher | d) seasons |
| 5. eager | e) having no value |

**C] State whether the following statements are true or false:** **(5)**

1. The four musicians never went to Bremen.
2. The ocean is called 'Mr. Ocean'.
3. The blue whale lives in the sea.
4. The ocean floor is flat.
5. Khashaba had many facilities for sports.

**D] Circle the odd man out :** **(4)**

1. bard, mew, glide, bleat
2. those, lose, nose
3. here, there, where
4. iron, glass, aluminum, silver

**QII A] Write the opposites for the following :** **(6)**

1. possible x
2. complex x
3. strange x
4. deep x
5. day x
6. strong x

**B] Write any two rhyming words for the following :** **(6)**

1. rest
2. near
3. sting
4. kind
5. look
6. high

**C] Frame a sentence of your own with the help of the following phrases : (4)**

1. turned up
2. on the island
3. jump for joy
4. set off

**D] Answer in one word : (4)**

1) Which body part digest the food?
2) Who is left behind in the school?
3) What colour are the clouds?
4) Name any one mechanical part of a robot.

**QIII A] Add 'est' to the following words : (4)**

1) long
2) high
3) happy
4) close

**B] Using two or more letters make other words : (4)**

1) exhausted
2) kingdom
3) immediately
4) merchandise

**C] Answer the following in one sentence each : (6)**

1) What order did the captain give his men?
2) Why is the girl sad?
3) Why did the frogs begin to jump for joy?
4) Where does the girl plan to go?
5) Name some of the things you find in every house.
6) What did the merchants sell?

**D] Answer in brief : (6)**

1) Why did the donkey have to leave the master's house ?
2) Which flowers are mentioned in the poem 'Baby's dress'? Describe each flower in one line.
3) How did the stag save the king's life?

## Grammar

**QIV Do as directed : (13)**

1. Wild animals are kept in cages.
   [Underline the subject in the above sentence]
2. Fill in the blanks with suitable articles :
   i) My father ___ honorable man.
   ii) Honesty is ___ best policy.
3. Write plural forms :
   i) mango ii) tooth
4. My <u>brother</u> played the role of <u>hero</u> in the school play .
   [Rewrite the sentence by changing the gender of the underlined words]
5. Dogs _____ are very faithful animals. (is/are)
   [Fill in the blank with the correct form of verb given in the bracket]
6. Write the past tense form of the following verbs :
   i) drink ii) stop iii) say iv) enjoy
7. The clas room was untidy.
   [Underline the adjective in the above sentence]
8. Mars, Venus, Earth, Jupiter - _____
   [Give a suitable group name]

9. Humpty dumpty sat on the wall.
   [Underline the preposition in the above sentence]
10. You can become a doctor. You can become a computer engineer.
   [Rewrite the above sentence by using a suitable conjunction]
11. The man spoke to Meena and Leena. The man asked Meena and Leena for a glass of water.
   [Rewrite the sentence using pronoun in place of the underlined words]

**B] Write an application to the Principal of your school asking for leave.** **(3)**

**C] Write an essay on the following topic :** **(4)**
'Our Annual Sports Day'

## All the best

Thakur Educational Trust's (Regd.)

# THAKUR VIDYA MANDIR HIGH SCHOOL & JUNIOR COLLEGE

**I Terminal Examination 2015-16**

**Subject : Maths**

**Std: III** **MARKS: 90**

**DATE - 21 /01 /2016** **Time : 2 hrs 45 mins**

**QI A] Fill in the blanks:** **6**

1. 7 T + 2 T = _____ T .
2. The difference between 500 and 300 is _____.
3. Nine threes are _____.
4. 5 and 2 make _____.
5. 9 H – 5 H = _____ H.
6. ☐ X 8 = 8 x 6.

**B] Match the following:** **6**

| A | B |
|---|---|
| 1) 13 x 6 | a) 102 |
| 2) 345 – 243 | b) 320 |
| 3) 8 + 8 + 8 | c) 5 H |
| 4) 8 T – 6 T | d) 78 |
| 5) 3 H 2 T | e) 2 T |
| 6) 3 H + 2 H | f) 24 |

**C] Arrange vertically and add :** **12**

1) 644 + 308 2) 309 + 91

3) 575 + 314 4) 437 + 123

5) 280 + 500 6) 172 + 517

**QII Do as directed :**

**1] Complete the following pattern :** **3**

1) AB BC CD _____ _____

2) ☐ ● ☐ ● ● ☐ ● ● ● _____ _____

3) △ ○ ☐ △ _____ _____

4) 11 22 33 44 _____ _____

**2] Draw two open figures and two closed figures of your choice :** **4**

**3] Write the time that each clock is showing :** **4**

1) 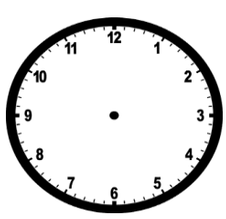

2) 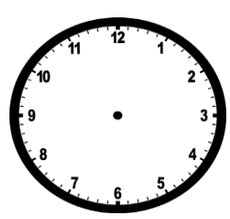

3) 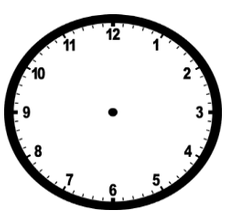

4) 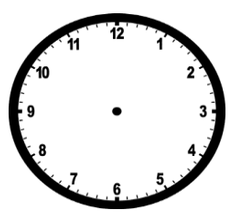

**4]**

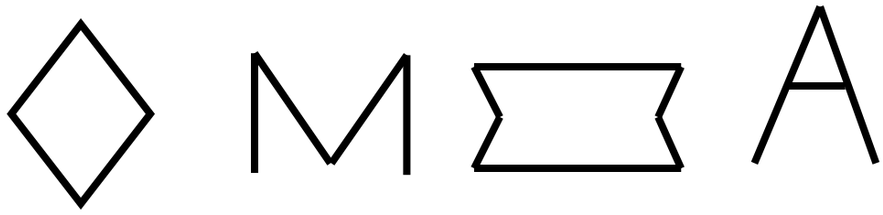

**Draw the lines of symmetry, wherever possible in the following figures :** **4**

**5]**

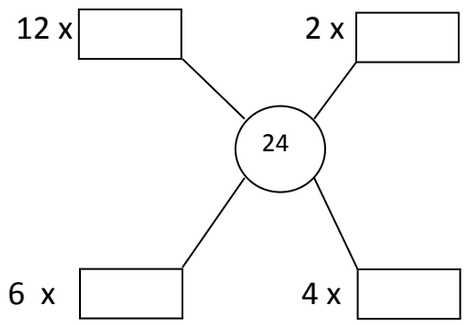

**Fill in the boxes :** **2**

**6] Multiply using lattice method :** **4**

a)

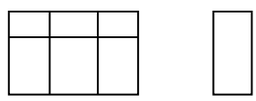

33 x 3

b)

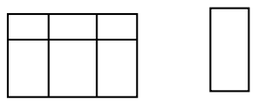

62 x 4

**7] Using the first fact, find the next product :** **3**

a)

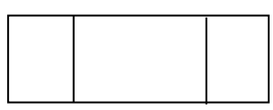

9 x 5 = 45

9 x 6 = ?

**Q III A] Multiply :** **12**

a) 3 6
X 9
_____
_____

b) 1 5
x 6
_____
_____

c) 2 2
x 8
_____
_____

d) 2 7
x 5
_____
_____

e) 4 2
x 7
_____
_____

f) 2 2
x 3
_____
_____

**B] Arrange vertically and subtract :** **12**

a) 407 – 240 b) 932 – 754 c) 731 – 248

d) 699 – 245 e) 881 – 500 f) 271 – 138

**C] Divide :** **10**

a) 29 ÷ 7 b) 49 ÷ 6 c) 64 ÷ 8

d) 36 ÷ 3 e) 27 ÷ 3

**QV Solve the following word problems :** **6**

1) Mary had ₹ 500. She bought books worth ₹ 275. How much money will be left with her ?
2) In a school library, there are 551 books in English and 249 books in Hindi. How many books are there altogether ?
3) 34 chocolates in one jar. How many chocolates in 9 such jars ?

# All the best

**Thakur Educational Trust's (Regd)**
**THAKUR VIDYA MANDIR HIGH SCHOOL & JUNIOR COLLEGE**
**II Terminal Examination 2015-16**
**Subject: EVS**

**Std:III** **Marks: 80**

**Date:** **Time : 2 hrs and 30 min**

## QIA) Fill in the blanks:(10)

1) Air is filled in the balloon , when we _____ in it.

2) People who do _____ work do not feel very hungry.

3) Many people prefer to use _____ as a fuel.

4) Water keeps the blood _____.

5)In the farms _____ are set up to scare the birds.

6) Cats love to drink _____.

7) When there is lack of water , we get _____.

8) There is _____ spread all around us .

9) _____ use the air dissolved in water for breathing.

10) In the presence of _____ , plants prepare their own food .

## Q1B) Write whether True or False: (8)

1) Air is tasteless and does not have smell.

2) Each chores in the family are important.

3) We use our eyes to understand the colours.

4) During exhalation, we take in the air.

5) The continuous breathing is called respiration.

6) Water chestnuts grow in water.

7) People from villages wash their clothes near river.

8) Fingers are the part of foot.

## Q1C) Match the pairs: (6)

| A | B |
|---|---|
| 1) Tongue | a) suck human blood |
| 2) Camphor | b) need air for survival |
| 3) Mosquitoes | c) combustible substance |
| 4) Neck | d) Bengal gram |
| 5) All living things | e) sense of taste |
| 6) Horse | g) joins the head and torso |

## QIIA) Name the following: (12)

1) Two public services available to all and are meant for everybody.

2) Two facilities provided by the school

3) Two festivals related with agriculture .

4) Two methods of cooking .

5) Two uses of water .

6) Two combustible substances .

**QIIB) Find the odd one out: (6)**

1) sparrow , crow , cow , hen . _____

2) blood, eyes , tears , sweat . _____

3) cow , sheep , bison , butterfly . _____

4) poori , samosa , idli , pakoda . _____

5) Radish , Cucumber , Onion , Potato . _____

6) shegadi , electric hot plate , cooking gas , stone . _____

**QIIC) Label the given diagrams:(6)**

**QIIIA) Answer the following : (6)**

1) What is meant by sensory organs ?

2) What is the best way to brush our teeth ?

3) Who takes care of us when we are ill ?

4) What should be ensured during quarrels ?

5) What is service ?

6) How do we differentiate a city from a village ?

**QIIIB) Give reasons:(10)**

1) We fall ill if our teeth are not clean .

2) We celebrate festivals.

3) We feel hungry after doing physical labour.

4) Community life is interdependent.

5) Games have an important place in our lives.

**QIIIC) Answer in brief:(12)**

1) What are the advantages of community life?

2) Write about the services provided by the bank.

3) How does a disabled person overcome his difficulties ?

4) What rules should be followed while using school facilities .

**QIV) Arrange the following in proper column : (4)**

1) watching television 2) riding a bicycle

3) painting the wall 4) playing chess

| Sedentary work | Physical work |
|---|---|
| | |
| | |

# ALL THE BEST

ठाकुर विदया मंदिर हायस्कूल ॲण्ड ज्युनियर कॉलेज

व्दितीय सत्र परीक्षा – **2015-16**

विषय – मराठी | गुण – **30**

दिनांक : **20.01.2016** | इयत्ता – तिसरी | वेळ – **1** तास **30** मि.

नाव : _____ तुकडी – | पट क :

**प्र. 1ला. रिकाम्या जागी योग्य स्वर लिहा.** (Fill in the blanks with correct swar) **2**

अ आ इ ____ उ ____ ऋ ए ____ ओ ____ अं अः

**प्र. 2रा. रिकाम्या जागी योग्य व्यंजन लिहा.** (Fill in the blanks with the correct vyanjan) **2**

य ____ ____ ____ ____

**प्र. 3रा. रिकाम्या जागी योग्य अक्षर लिहा.** (Fill in the blanks with the correct letter) **3**

1) ह् + आ = ____ 2) ज्ञ् + ____ = ज्ञी

3) ____ + अं = तं 4) स् + ओ = ____

5) ळ् + ____ = ळ 6) ____ + ऐ = पै

**प्र. 4 था. खालील चित्र व शब्दांच्या योग्य जोडया जुळवा.** **5**

(Match the picture with their proper words)

1)

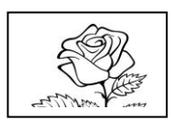

जंगल

2)

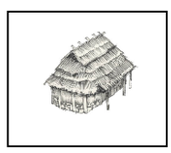

जिराफ

3)

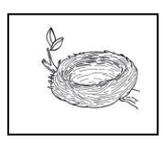

झोपडी

4)

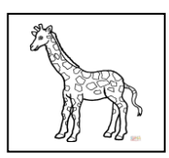

गुलाब

5) घरटे

**प्र. 5वा. खालील शब्द पूर्ण करा.** **2**

(Complete the words)

1) ____ण 2) शेपू____

3) ____गडी 4) ____टा

प्र. 6वा. अ) खालील मराठी शब्दांचे अर्थ इंग्रजीत लिहा. **3**

(Write the meanings of the following words in English)

1) छत्री – _____

2) गाव – _____

3) चहा – _____

ब) खालील इंग्रजी शब्दांचे अर्थ मराठीत लिहा. **3**

(Write the meanings of the following words in Marathi)

1) coins - _____

2) fun - _____

3) friend - _____

प्र.7वा अ) वचन बदला (Write singular or plural ) **2**

1 कांदे –

2 बदक –

ब) खालील मराठी अंक मराठी शब्दात लिहा. **3**

(Write numbers name in Marathi)

1) 20 _____

2) 8 _____

3) 15 _____

प्र. 8वा. खालील प्रश्नांची एका शब्दात उत्तरे लिहा. **5**

(Answer in one word)

1) दिव्याचे चित्र कोणी काढले ? _____

2) बागेत डोलणारी फुले कोणाला म्हटले आहे ? _____

3) फळयावर मीनाने काय लिहिले ? _____

4) मांजरामागे कोण धावत आहे ? _____

5) बाहुली कशी होती ? _____

**हार्दिक शुभेच्छा**

ठाकुर विद्या मंदिर हायस्कूल एण्ड ज्युनियर कॉलेज
द्वितीय सत्र परीक्षा – 2015–16

नाम _____ वर्ग _____ कमांक _____

विषय – हिन्दी अंक – 30

दिनांक : 22.01.2016 कक्षा – तीसरी समय : 1 घंटा 30 मिनट

**प्र. 1. बारहखडी लिखिएः (Write Barahkhadi)** **2**

अ) द _____ _____ _____ _____ _____

_____ _____ _____ _____ _____ _____

ब) ल _____ _____ _____ _____ _____

_____ _____ _____ _____ _____ _____

**प्र. 2. रिक्त स्थानो में उचित अक्षर लिखिएः (Fill in the blanks with the correct letter)** **3**

1. र् + ऊ = _____ 2. न् + ऋ = _____

3. क् + _____ = को

**प्र. 3. जोडियॉ मिलाओः (Match the column)** **4**

1) 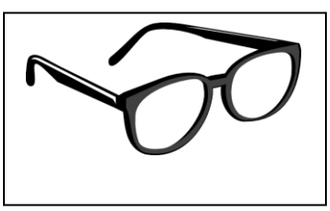

अ) नर्स

2) 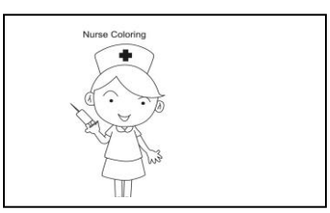


ब) बाँसुरी

3) 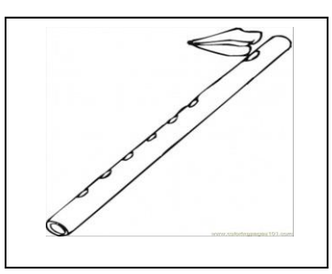

स) अंगूर

4) 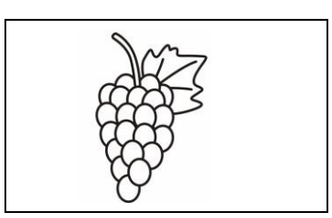

द) ऐनक

प्र. 4. वर्णों को जोडकर शब्द बनाइएः **(Join the letters & make a word)** **5**

1. _____ + त = रेत
2. कौ + न = _____
3. _____ + दा = मंदा
4. क + र् + म = _____
5. _____ + ह = ग्रह

प्र. 5. किन्ही पाँच रंगो के नाम हिन्दी में लिखिए । **5**

**(Write any five colours name in hindi)**

1. _____ 2. _____ 3. _____

4. _____ 5. _____

प्र. 6. किन्ही पाँच विभिन्न अंगो के नाम हिन्दी में लिखिए । **5**

**(Write any five parts of body in hindi)**

1. _____ 2. _____ 3. _____

4. _____ 5. _____

प्र. 7. नीचे दिए गए अंग्रेजी अंको को हिन्दी अंको और शब्दों में लिखिए । **6**
(Write following English numbers in Hindi numbers & words)

| English numbers | Hindi numbers | Hindi words |
|---|---|---|
| अ) 5 | _____ | _____ |
| ब) 14 | _____ | _____ |
| स) 20 | _____ | _____ |

**शुभकामनाएँ**